Name: _____ Date: _____

Handout 4 – 8
Section 28

Reinforcement

ANSWER KEY

Equivalent Expressions – Equalities and Inequalities – Decimal Numbers and Fractions – Fractions and Percentages

1. Write the correct symbol between the expressions: = or ≠.

a) 41 + 13 **=** 6 × 9

b) 89 – 28 **≠** 30 + 28

c) 8 × 4 **≠** 40 – 4

d) 60 + 8 **=** 80 – 12

My calculations

2.

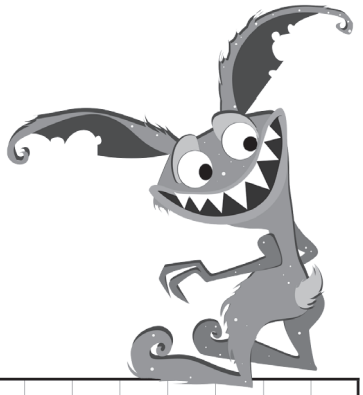

Match the equivalent expressions.

a) 45 × 3

b) 200 + 4

c) 567 – 234

51 × 4

215 + 118

75 + 60

My calculations

© **ERPI** Reproduction and/or adaptation authorized solely for classroom use with the *Numbers*, 2nd Edition, workbooks.

Name: _____ Date: _____

3. Write the decimal number, the fraction and the percentage that match the coloured part of each grid.

	Representation	Decimal Number	Fraction	Percentage
a)	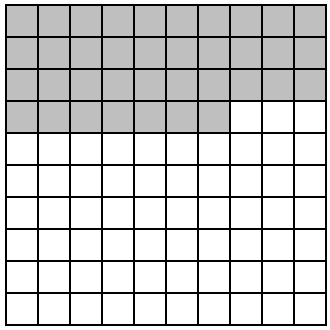	0.37	$\frac{37}{100}$	37%
b)	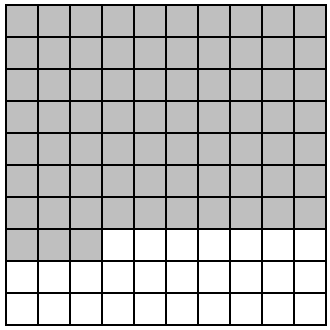	0.73	$\frac{73}{100}$	73%
c)	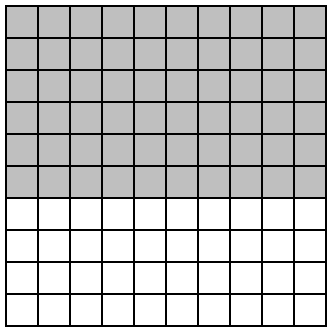	0.60	$\frac{60}{100}$	60%
d)	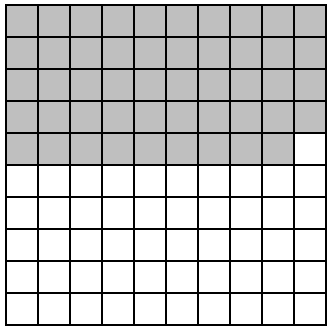	0.49	$\frac{49}{100}$	49%

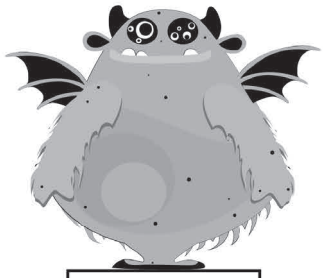

© **ERPI** Reproduction and/or adaptation authorized solely for classroom use with the *Numbers*, 2nd Edition, workbooks.