Name: _____ Date: _____

Handout 4 – 2
Section 22

Reinforcement

Multiplication

ANSWER KEY

1. Find the products. **Represent** the multiplications if you need to.

a)

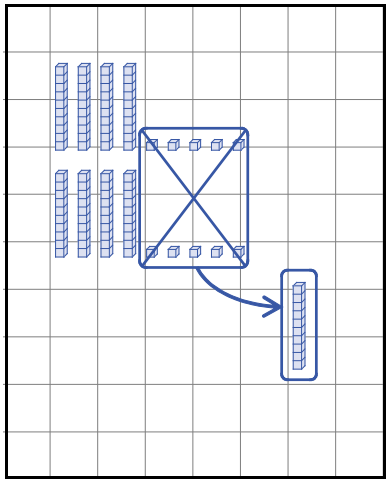

$$\begin{array}{r} {\scriptstyle 1} \\ 45 \\ \times\ \ 2 \\ \hline \boxed{90} \end{array}$$

b)

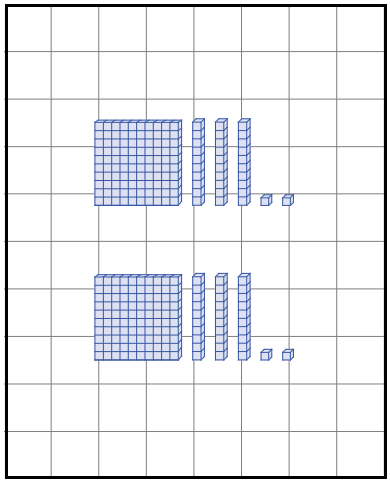

$$\begin{array}{r} 132 \\ \times\ \ 2 \\ \hline \boxed{264} \end{array}$$

c)

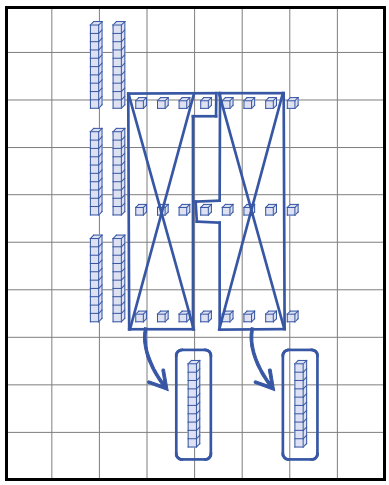

$$\begin{array}{r} {\scriptstyle 2} \\ 28 \\ \times\ \ 3 \\ \hline \boxed{84} \end{array}$$

d)

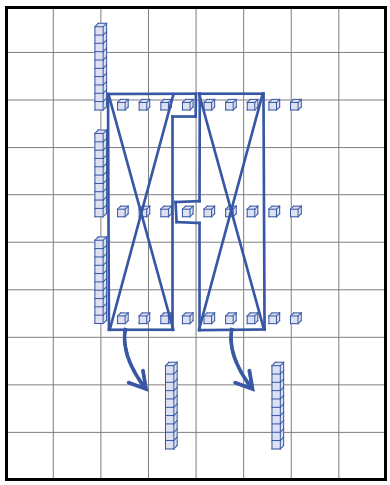

$$\begin{array}{r} {\scriptstyle 2} \\ 19 \\ \times\ \ 3 \\ \hline \boxed{57} \end{array}$$

e)

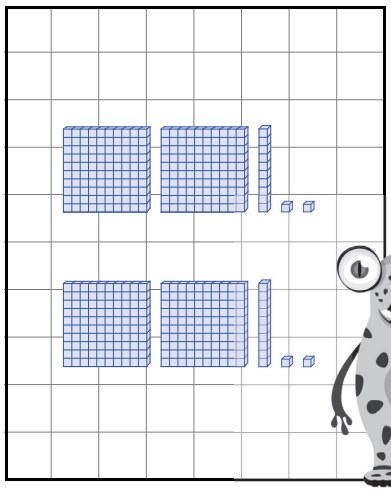

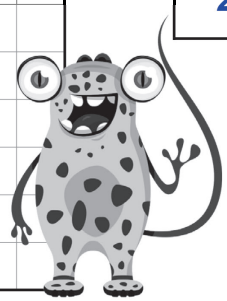

$$\begin{array}{r} 212 \\ \times\ \ 2 \\ \hline \boxed{424} \end{array}$$

f)

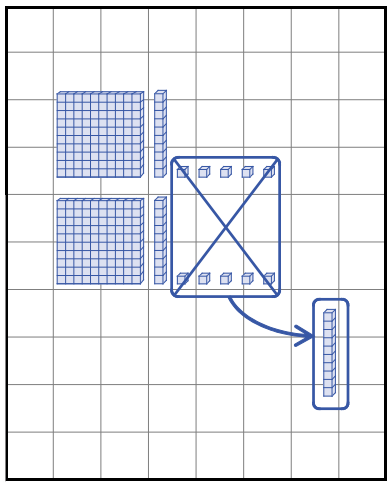

$$\begin{array}{r} {\scriptstyle 1} \\ 115 \\ \times\ \ 2 \\ \hline \boxed{230} \end{array}$$

© **ERPI** Reproduction and/or adaptation authorized solely for classroom use with the *Numbers*, 2nd Edition, workbooks.

Name: _____ Date: _____

2. **Solve** the problems.

a)

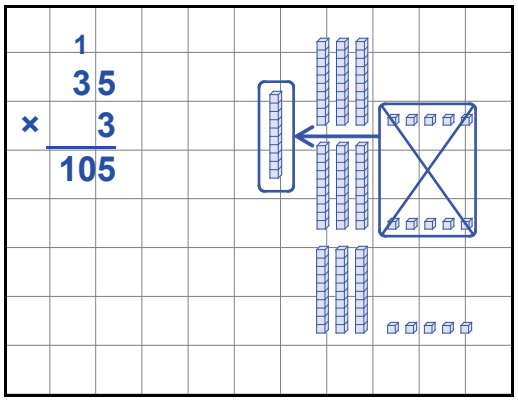

There are 35 3-headed monsters at a concert. How many heads are there in the concert hall?

There are **105** heads.

b)

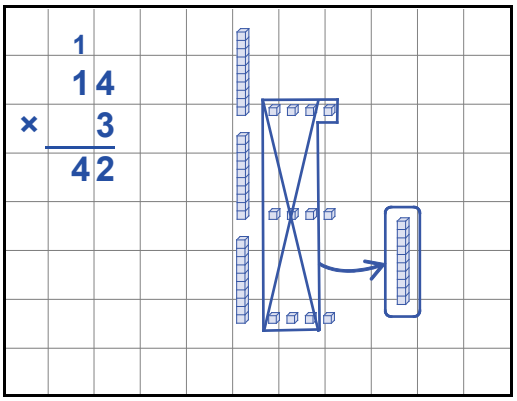

14 monsters each eat 3 flies for a snack. How many flies did the monsters eat in all?

They ate **42** flies.

c)

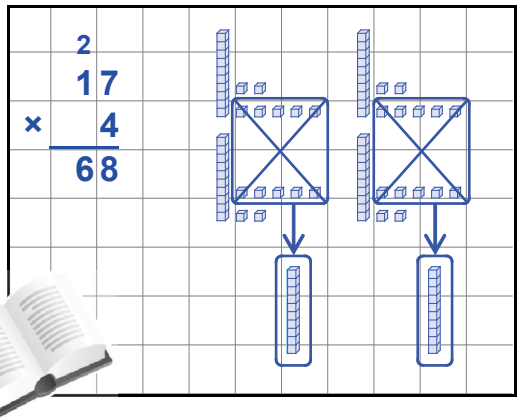

Lee has a lot of books about monsters! In his bookcase, he has 4 shelves of 17 books on monsters. How many books on monsters does he have?

Lee has **68** books on monsters.

d)

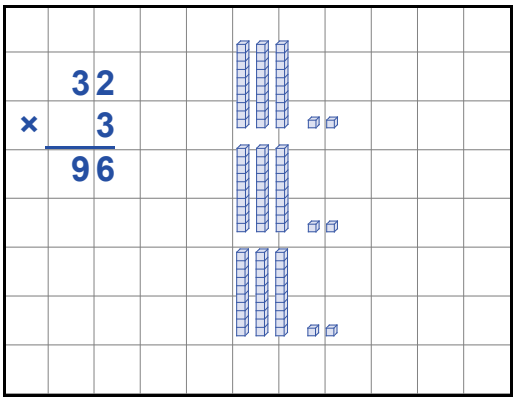

Megan painted 32 green monster footprints. Now she wants to paint 3 times more red ones. How many red monster footprints will she paint?

Megan will paint **96** red monster footprints.

© **ERPI** Reproduction and/or adaptation authorized solely for classroom use with the *Numbers*, 2nd Edition, workbooks.