Name: _____ Date: _____

Handout
3 – 6
Section 20

Reinforcement

Equivalent Fractions

1. Write the missing denominators.

a)

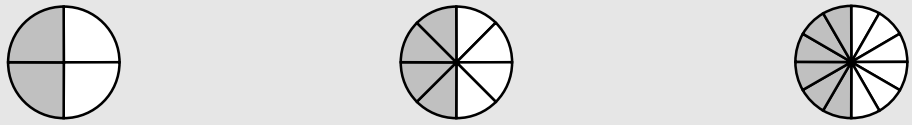

$\frac{2}{4}$ $\frac{4}{\square}$ $\frac{6}{\square}$

b)

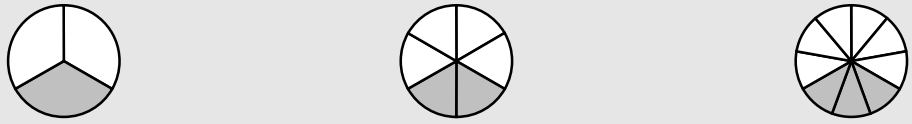

$\frac{1}{3}$ $\frac{2}{\square}$ $\frac{3}{\square}$

c)

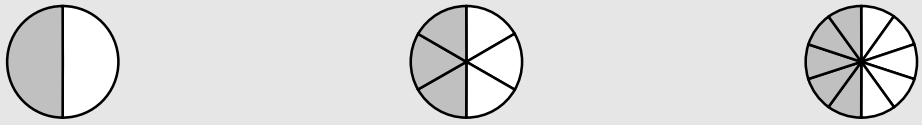

$\frac{1}{2}$ $\frac{3}{\square}$ $\frac{5}{\square}$

d)

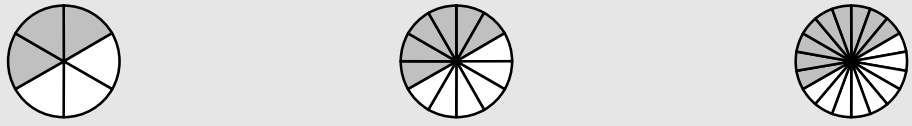

$\frac{3}{6}$ $\frac{6}{\square}$ $\frac{9}{\square}$

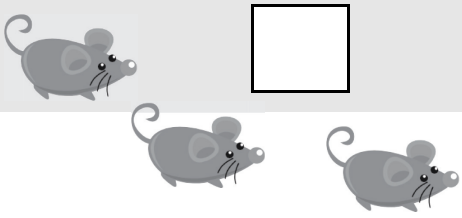

© **ERPI** Reproduction and/or adaptation authorized solely for classroom use with the *Numbers*, 2nd Edition, workbooks.

Name: _____ Date: _____

2. Write the numerator needed to make the 2 fractions equivalent.

a)

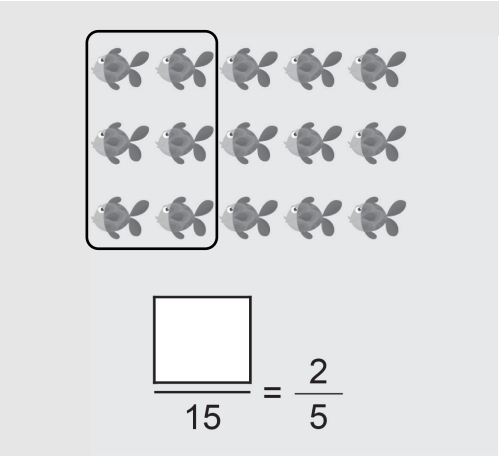

$\frac{\square}{15} = \frac{2}{5}$

b)

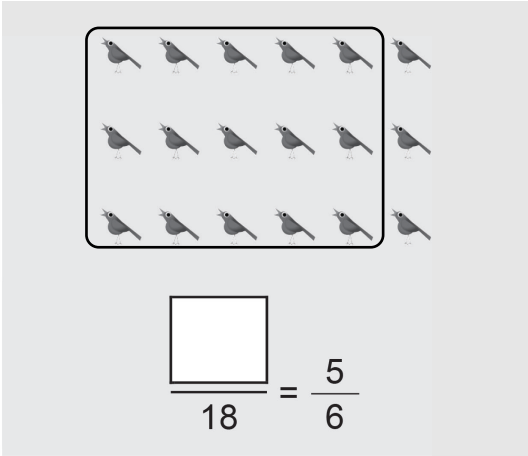

$\frac{\square}{18} = \frac{5}{6}$

c)

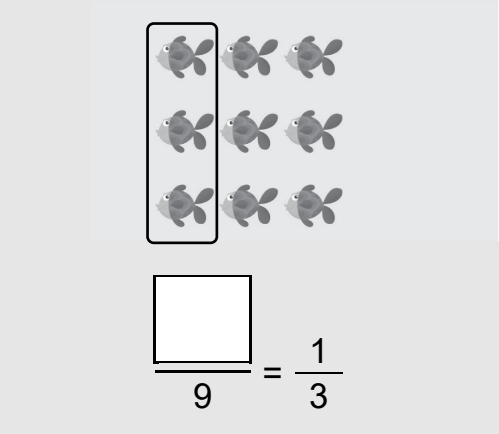

$\frac{\square}{9} = \frac{1}{3}$

d)

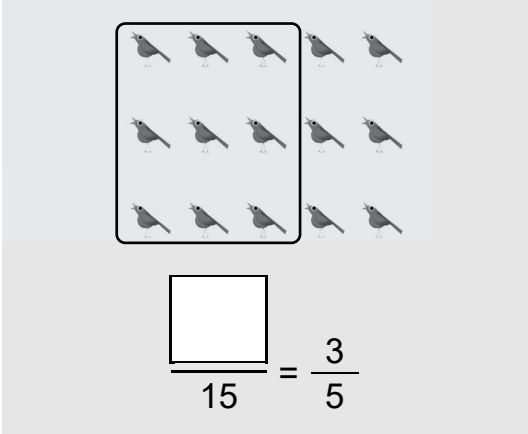

$\frac{\square}{15} = \frac{3}{5}$

3.

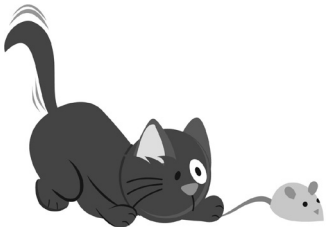

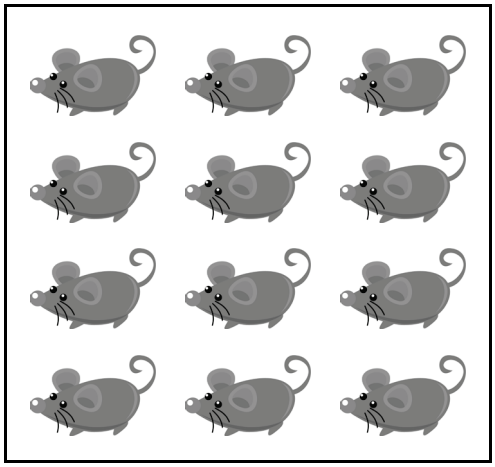

When Mouser goes hunting, he catches 1 out of 3 mice. If he chases 12 mice one evening, how many should he catch?

Mouser should catch ☐ mice.

© **ERPI** Reproduction and/or adaptation authorized solely for classroom use with the *Numbers*, 2nd Edition, workbooks.