## Handout 3 – 4

#### Reinforcement

ANSWER KEY

3 – 4 Section 18

# **Multiplication and Multiplication Tables – Division**

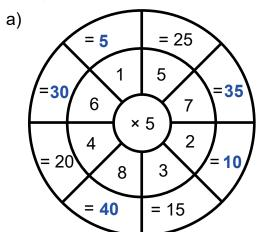
1. Find the products.

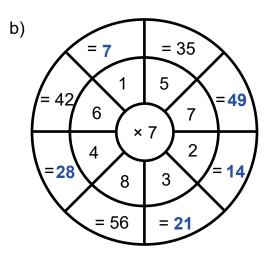
2. Fill in the multiplication table.

(×>	0	1	3	7	9	10
3	0	3	9	21	27	30
6	0	6	18	42	54	60
8	0	8	24	56	72	80
9	0	9	27	63	81	90

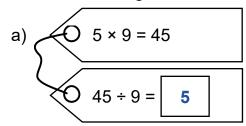


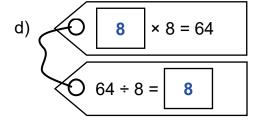
3. Complete the multiplication wheels.



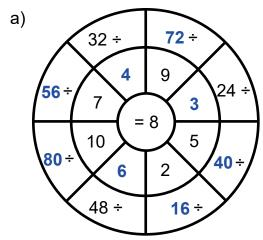


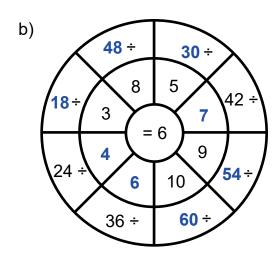
#### 4. Write the missing numbers.





#### **5.** Complete the division wheels.





### **6. Solve** each problem. **Write** the corresponding equation.

a) At the pet shop, there are 6 cages and 42 birds in all. Each cage contains the same number of birds. How many birds are there in a cage?

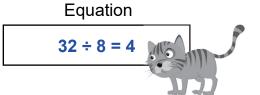
Equation  $42 \div 6 = 7$ 

birds in a cage. There are

b) 8 kittens share 32 balls equally. How many balls does each kitten have?

Each kitten has





2