Name: _____ Date: _____

Handout
3 – 5
Section 19

Reinforcement

Division with a Remainder

1. Find the quotients. **Represent** the divisions to help you.
Write the remainder in the form of a fraction.

a)

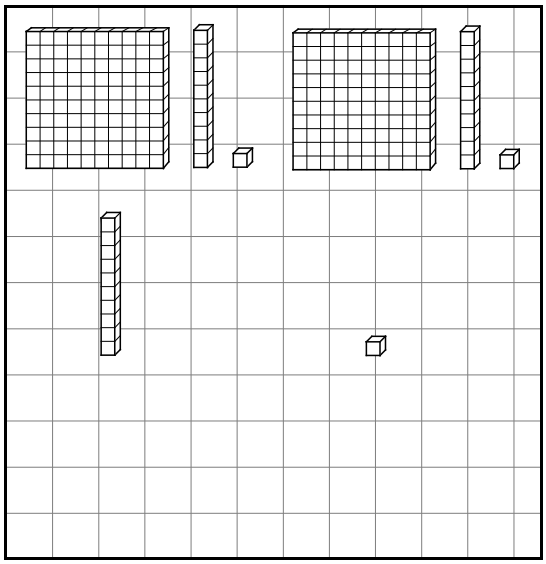

233 ÷ 2 = ☐

b)

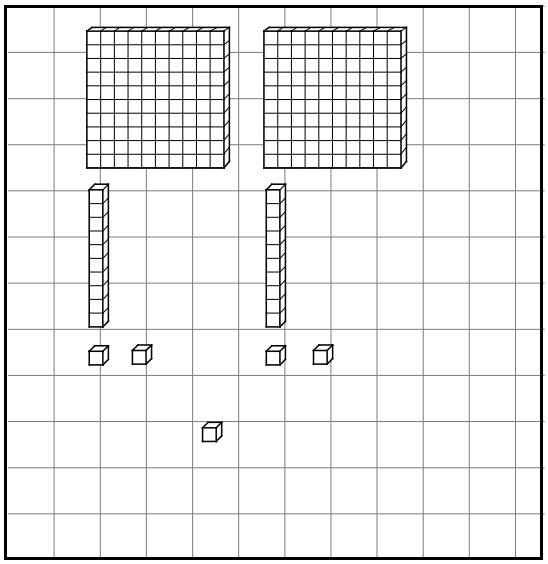

225 ÷ 2 = ☐

c)

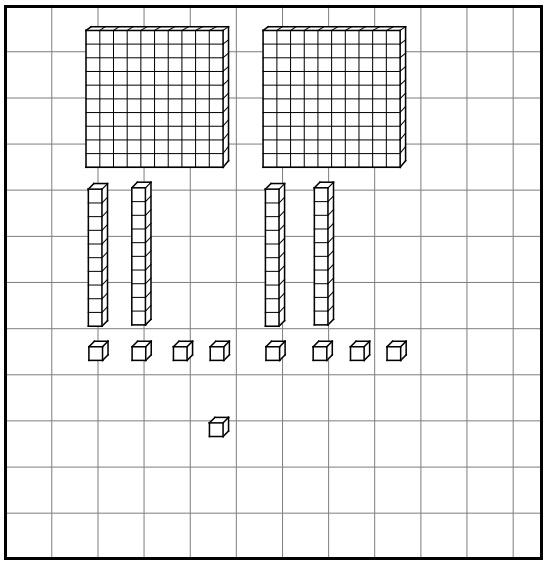

249 ÷ 2 = ☐

d)

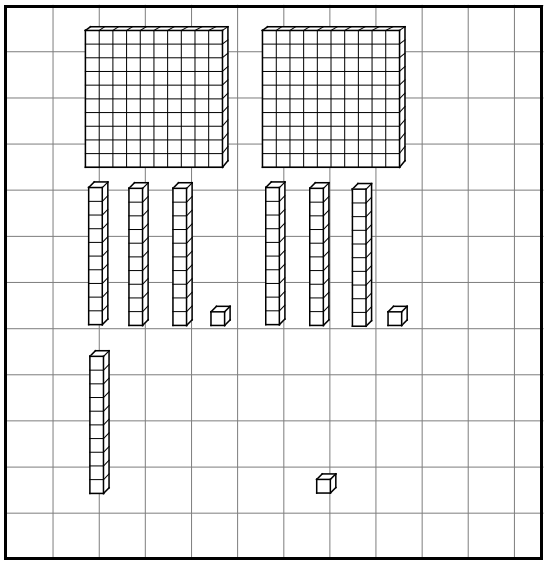

273 ÷ 2 = ☐

© **ERPI** Reproduction and/or adaptation authorized solely for classroom use with the *Numbers*, 2nd Edition, workbooks.

Name: _____ Date: _____

2. **Represent** each division. **Find** the quotient. **Write** the remainder in the form of a fraction.

a) 63 ÷ 2 = ☐

b) 25 ÷ 2 = ☐

c) 47 ÷ 2 = ☐

3.

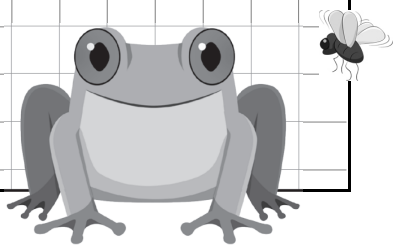

Two frogs ate a total of 83 flies. If the two frogs ate the same number of flies, how many flies did each frog eat?

Each frog ate ☐ flies.

4. Lola and Eva shared 113 nuts equally. How many nuts did each girl get?

Lola and Eva each got ☐ nuts.

© **ERPI** Reproduction and/or adaptation authorized solely for classroom use with the *Numbers*, 2nd Edition, workbooks.