Name: _____ Date: _____

Handout 2 – 5 Section 13

Reinforcement

Fractions – Comparing Fractions

ANSWER KEY

1.

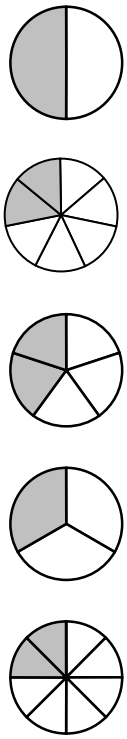

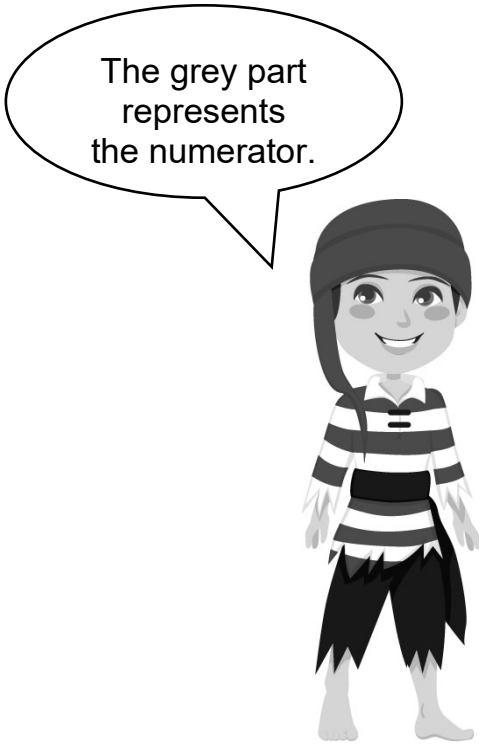

Match each fraction to the correct circle.

a) $\frac{2}{7}$

b) $\frac{2}{8}$

c) $\frac{1}{2}$

d) $\frac{2}{5}$

e) $\frac{1}{3}$

2. Complete each fraction by writing the numerator.

a) 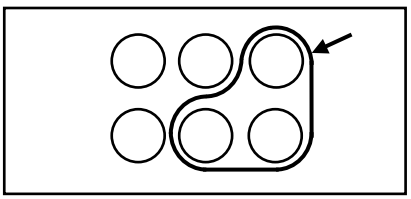

$\frac{3}{6}$

b) 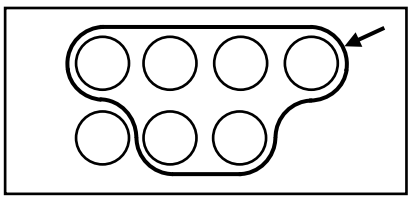

$\frac{6}{7}$

c) 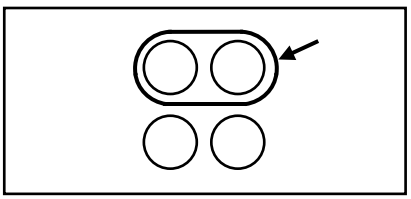

$\frac{2}{4}$

d) 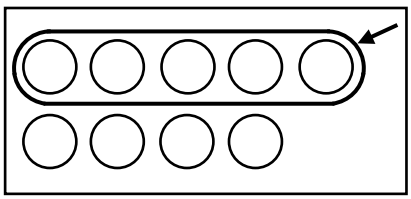

$\frac{5}{9}$

© **ERPI** Reproduction and/or adaptation authorized solely for classroom use with the *Numbers*, 2nd Edition, workbooks.

Name: _____ Date: _____

3. Complete each fraction by writing the denominator.

a) 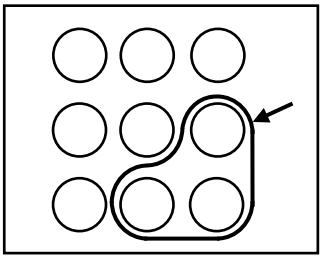

$\frac{3}{9}$

b) 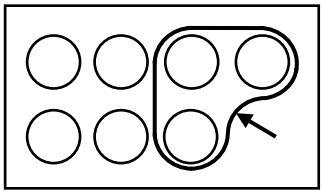

$\frac{3}{7}$

c) 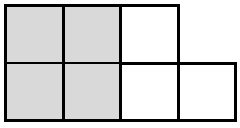

$\frac{4}{7}$

d) 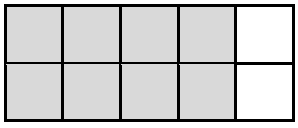

$\frac{8}{10}$

4. Write the fraction represented by the grey part of each figure.

a) 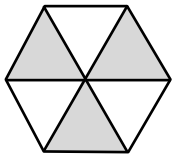

$\frac{3}{6}$

b) 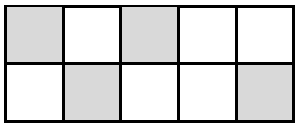

$\frac{4}{10}$

c) 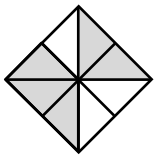

$\frac{5}{8}$

d) 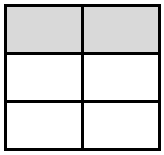

$\frac{2}{6}$

5. Represent the fractions and then **compare** them using <, > or =.

a) 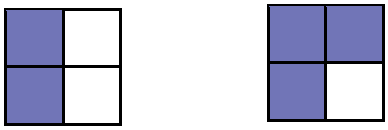

$\frac{2}{4}$ < $\frac{3}{4}$

b) 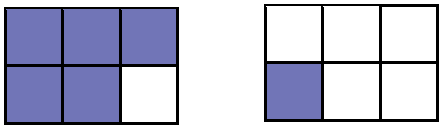

$\frac{5}{6}$ > $\frac{1}{6}$

c) 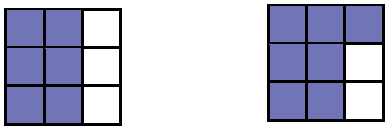

$\frac{6}{9}$ < $\frac{7}{9}$

d) 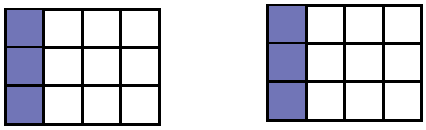

$\frac{3}{12}$ = $\frac{3}{12}$

© **ERPI** Reproduction and/or adaptation authorized solely for classroom use with the *Numbers*, 2nd Edition, workbooks.