Name: _____ Date: _____

Handout
2 – 1
Section 9

Reinforcement

Angles – Parallel and Perpendicular Lines

ANSWER KEY

1. Look at the angles in each figure.
Write the number of each type of angle.

a)

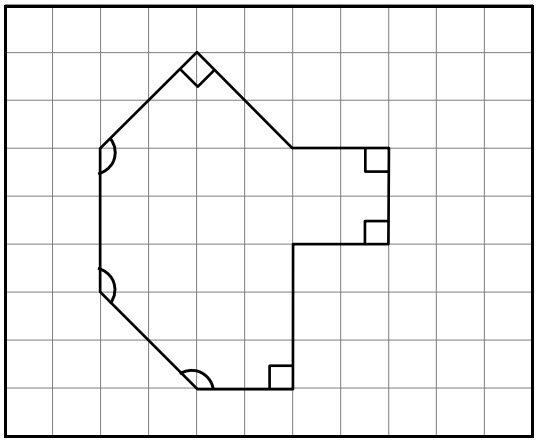

Right angles: **4**

Acute angles: **0**

Obtuse angles: **3**

b)

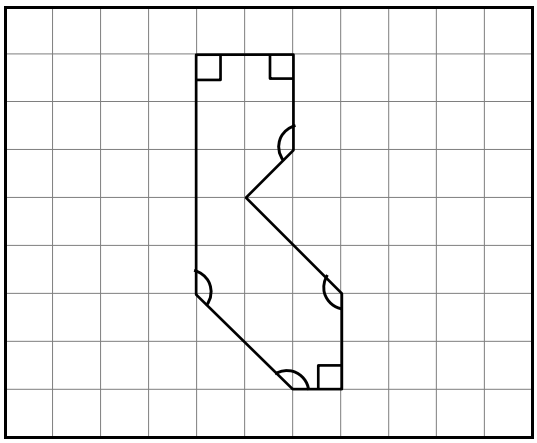

Right angles: **3**

Acute angles: **0**

Obtuse angles: **4**

2.

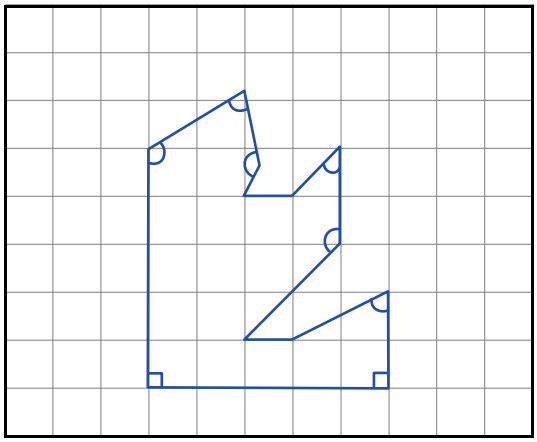

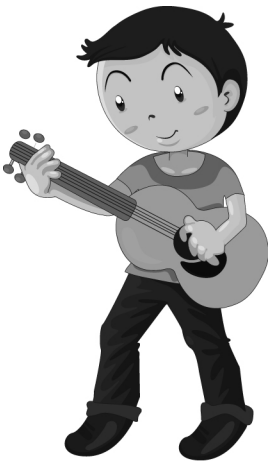

Draw a figure with at least

- 2 right angles
- 3 acute angles
- 2 obtuse angles

Sample answer:

© **ERPI** Reproduction and/or adaptation authorized solely for classroom use with the *Numbers*, 2nd Edition, workbooks.

Name: _____ Date: _____

3.

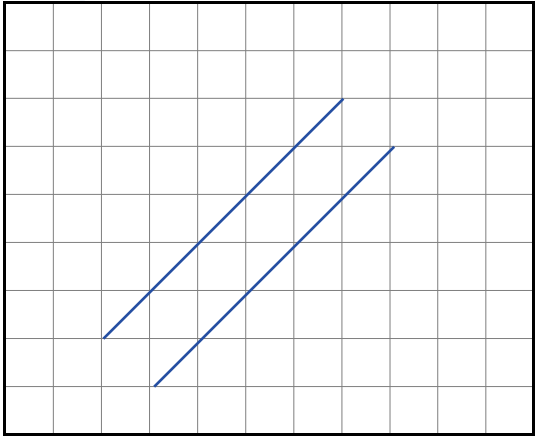

Draw 2 parallel lines.

Sample answer:

4.

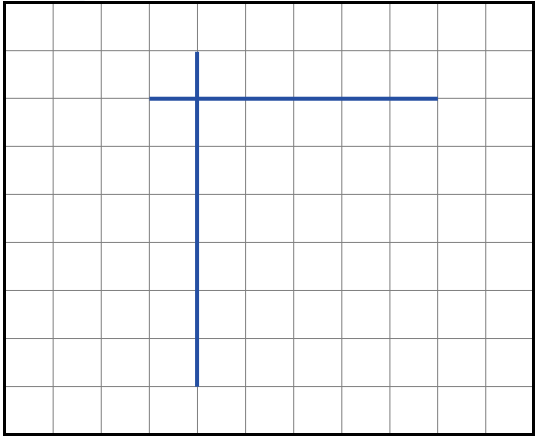

Draw 2 perpendicular lines.

Sample answer:

5. Draw 2 different figures that contain both parallel and perpendicular lines.

Sample answers:

a)

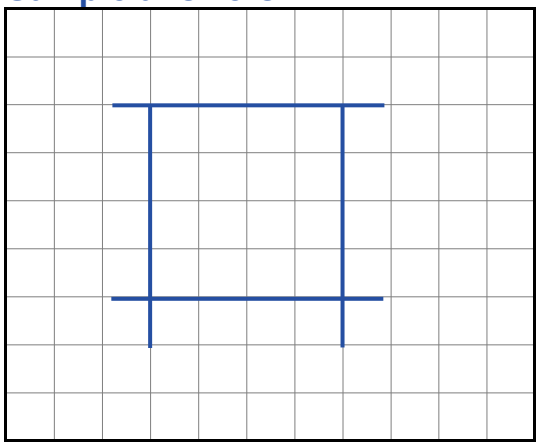

b)

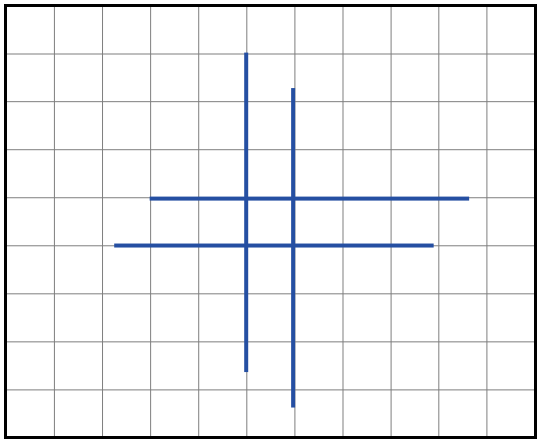

6.

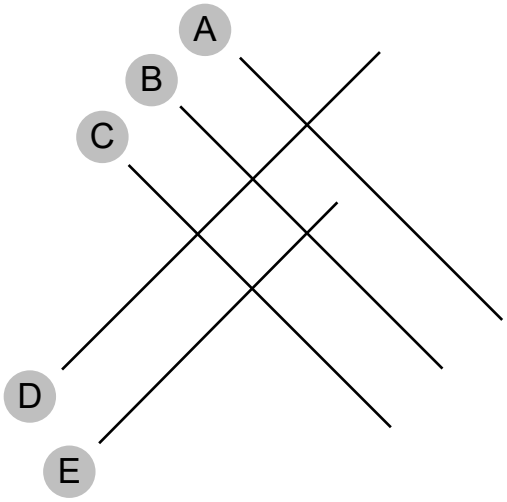

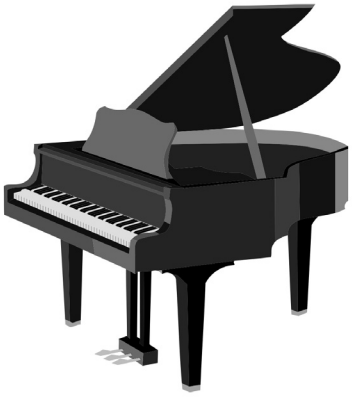

Look at the lines. **Write** the correct symbol: // or ⊥.

a) A [⊥] D

b) B [//] C

c) B [⊥] E

d) A [//] C

e) D [//] E

© **ERPI** Reproduction and/or adaptation authorized solely for classroom use with the *Numbers*, 2nd Edition, workbooks.