Name: _____ Date: _____

**Handout 1 – 8**
**Section 8**

Reinforcement

# Missing Terms

ANSWER KEY

**1. Write** the equation you must solve to find each missing term.

a) 24 + ■ = 49 — **49 – 24 = ■**

b) ■ – 28 = 35 — **35 + 28 = ■**

c) 88 – ■ = 29 — **88 – 29 = ■**

d) 66 + ■ = 99 — **99 – 66 = ■**

e) 47 – ■ = 23 — **47 – 23 = ■**

f) ■ + 37 = 68 — **68 – 37 = ■**

**2. Match** each number to the correct equation.

a) 162
b) 277
c) 53
d) 81
e) 61
f) 352

77 + **61** = 138

**352** + 46 = 398

221 + **162** = 383

**277** – 52 = 225

92 + **53** = 145

182 – **81** = 101

**My calculations**

| | | |
|---|---|---|
| 138 − 77 = 61 | 398 − 46 = 352 | 383 − 221 = 162 |
| 225 + 52 = 277 | 145 − 92 = 53 | 182 − 101 = 81 |

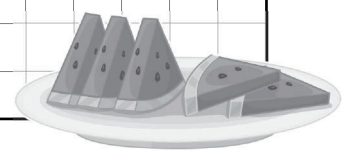



© **ERPI** Reproduction and/or adaptation authorized solely for classroom use with the *Numbers*, 2nd Edition, workbooks.

Name: _____ Date: _____

**3. Find** the missing terms.

a) 87 + 76 = 163

b) 27 + 56 = 83

c) 114 − 85 = 29

d) 82 − 67 = 15

e) 76 + 38 = 114

**My calculations**

$$\begin{array}{r} {}^{5}{}_{1}\,\cancel{1}63 \\ -\ 76 \\ \hline 87 \end{array} \qquad \begin{array}{r} {}^{7}{}_{1}\,\cancel{8}3 \\ -\ 27 \\ \hline 56 \end{array} \qquad \begin{array}{r} {}^{0}{}_{1}\,1\cancel{1}4 \\ -\ 29 \\ \hline 85 \end{array} \qquad \begin{array}{r} {}^{1}\,67 \\ +\ 15 \\ \hline 82 \end{array} \qquad \begin{array}{r} {}^{0}{}_{1}\,1\cancel{1}4 \\ -\ 38 \\ \hline 76 \end{array}$$

**4. Solve** the problems.

a)

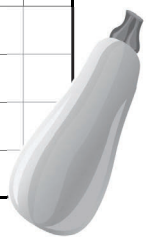

The monster chef has 46 zucchini cakes. He would like to have 94. How many more zucchini cakes does he have to make?

He has to make 48 more cakes.

**My calculation**

$$\begin{array}{r} {}^{8}{}_{1}\,\cancel{9}4 \\ -\ 46 \\ \hline 48 \end{array}$$

b)

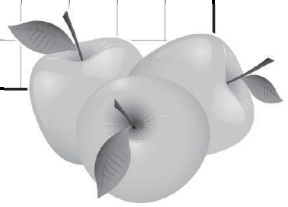

A greedy monster loves apples. This morning, she ate 38 apples. She wants to eat a total of 74 apples today. How many more apples does she plan to eat?

She plans to eat 36 more apples.

**My calculation**

$$\begin{array}{r} {}^{6}{}_{1}\,\cancel{7}4 \\ -\ 38 \\ \hline 36 \end{array}$$

© **ERPI** Reproduction and/or adaptation authorized solely for classroom use with the *Numbers*, 2nd Edition, workbooks.