Name: _____ Date: _____

Handout
1 – 8
Section 8

Reinforcement

Missing Terms

1. Write the equation you must solve to find each missing term.

a) 24 + ■ = 49

b) ■ – 28 = 35

c) 88 – ■ = 29

d) 66 + ■ = 99

e) 47 – ■ = 23

f) ■ + 37 = 68

2.

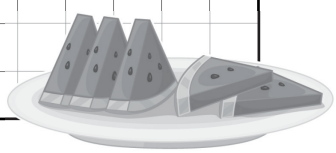

Match each number to the correct equation.

a) 162 ● ● 77 + ☐ = 138

b) 277 ● ● ☐ + 46 = 398

c) 53 ● ● 221 + ☐ = 383

d) 81 ● ● ☐ – 52 = 225

e) 61 ● ● 92 + ☐ = 145

f) 352 ● ● 182 – ☐ = 101

My calculations

© **ERPI** Reproduction and/or adaptation authorized solely for classroom use with the *Numbers*, 2nd Edition, workbooks.

Name: _____ Date: _____

3. Find the missing terms.

a) ☐ + 76 = 163

b) 27 + ☐ = 83

c) 114 − ☐ = 29

d) ☐ − 67 = 15

e) ☐ + 38 = 114

My calculations

4. Solve the problems.

a)

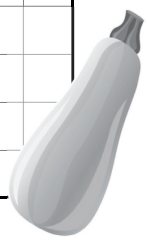

The monster chef has 46 zucchini cakes. He would like to have 94. How many more zucchini cakes does he have to make?

He has to make ☐ more cakes.

My calculation

b)

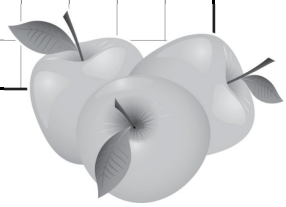

A greedy monster loves apples. This morning, she ate 38 apples. She wants to eat a total of 74 apples today. How many more apples does she plan to eat?

She plans to eat ☐ more apples.

My calculation

© **ERPI** Reproduction and/or adaptation authorized solely for classroom use with the *Numbers*, 2nd Edition, workbooks.