Name: _____ Date: _____

Handout
1 – 6
Section 8

Enrichment

Magic Squares

In a magic square, the sum of the numbers in each row, column and diagonal is the same number.

Complete the following magic squares.

a)

	9	2	→ 15
	5		→ 15
			→ 15
↓ 15	↓ 15	↓ 15	↘ 15

b)

15			6	→ 34
4		16		→ 34
	11	2		→ 34
	8		12	→ 34
↓ 34	↓ 34	↓ 34	↓ 34	↘ 34

c)

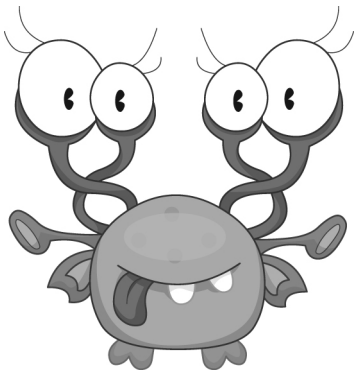

17		1	8	15	→ 65
	5	7	14		→ 65
4	6	13		22	→ 65
10			21	3	→ 65
	18				→ 65
↓ 65	↓ 65	↓ 65	↓ 65	↓ 65	↘ 65

© **ERPI** Reproduction and/or adaptation authorized solely for classroom use with the *Numbers*, 2nd Edition, workbooks.