Name: _____ Date: _____

Handout 1 – 6
Section 6

Reinforcement

Adding Big Numbers – Subtracting Big Numbers

1. Find the sums.

a) 256 + 842 = ☐

b) 1014 + 1785 = ☐

c) 1285 + 1053 = ☐

d) 1729 + 639 = ☐

e) 2543 + 2267 = ☐

f) 946 + 989 = ☐

g) 888 + 877 = ☐

h) 2784 + 1230 = ☐

i) 2400 + 1797 = ☐

j) 2623 + 1367 = ☐

k) 933 + 908 = ☐

l) 1666 + 2400 = ☐

2. Solve the problems.

a)

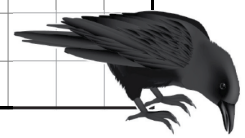

Last year, Maya the witch captured 1922 crows. This year, she captured 1190 crows. How many crows did she capture in all?

Maya captured ☐ crows in all.

My calculation

b)

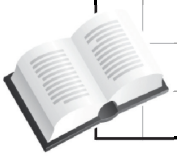

Last year, Iago the wizard cast 1672 spells. This year, he cast 1118 spells. How many spells did he cast in all?

Iago cast ☐ spells in all.

My calculation

© **ERPI** Reproduction and/or adaptation authorized solely for classroom use with the *Numbers*, 2nd Edition, workbooks.

Name: _____ Date: _____

3. Find the differences.

a) 986 − 476 = ☐

b) 1239 − 1062 = ☐

c) 2248 − 1072 = ☐

d) 3958 − 2703 = ☐

e) 3608 − 1256 = ☐

f) 1672 − 1057 = ☐

g) 1006 − 797 = ☐

h) 3899 − 2764 = ☐

i) 3000 − 2056 = ☐

j) 3999 − 2485 = ☐

k) 2004 − 865 = ☐

l) 902 − 730 = ☐

4. Solve the problems.

a)

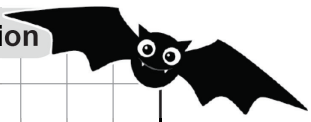

Gisella captured 2746 bats, but 1228 of them escaped. How many bats does she have left?

Gisella has ☐ bats left.

My calculation

b)

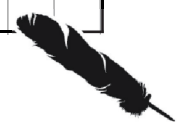

Nestor had 3797 feathers, but he lost 289 of them. How many feathers does he have left?

Nestor has ☐ feathers left.

My calculation

© **ERPI** Reproduction and/or adaptation authorized solely for classroom use with the *Numbers*, 2nd Edition, workbooks.