Name: _____ Date: _____

Handout
1 – 1
Section 1

Reinforcement

Representing a Number

ANSWER KEY

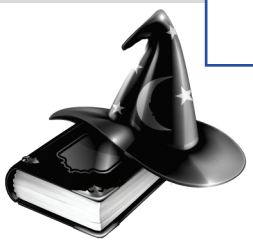

1. Match each representation to the correct number.

a)

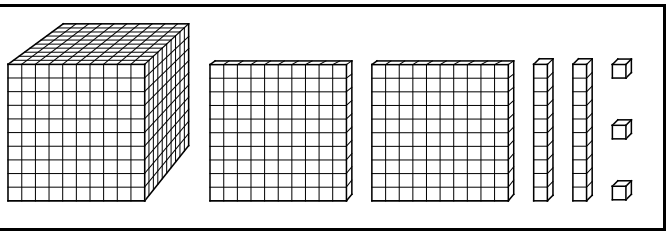

b)

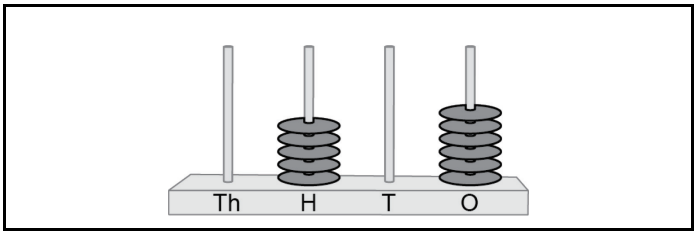

c)

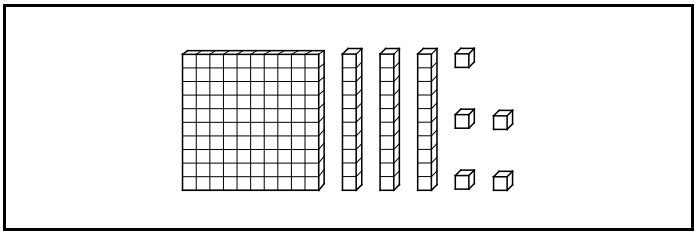

d)

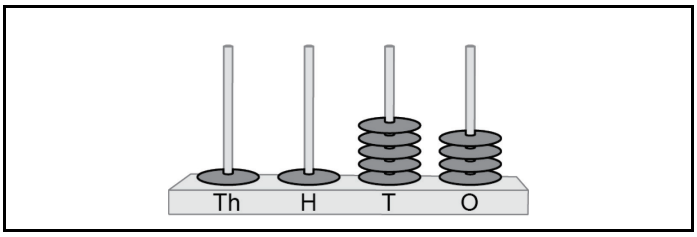

e)

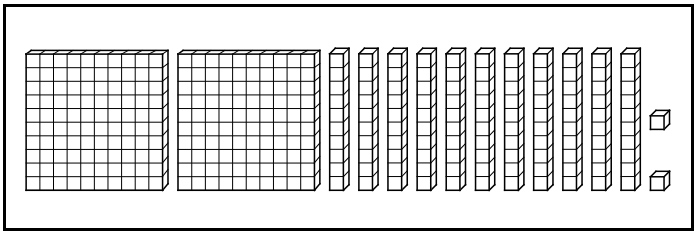

f)

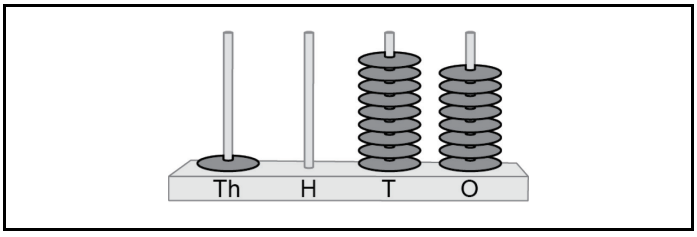

- Five hundred six
- One hundred thirty-five
- One thousand two hundred twenty-three
- Three hundred twelve
- One thousand one hundred fifty-four
- One thousand ninety-eight

© **ERPI** Reproduction and/or adaptation authorized solely for classroom use with the *Numbers*, 2nd Edition, workbooks.

Name: _____ Date: _____

2. Write the numbers represented by the blocks and the abacuses.

a)

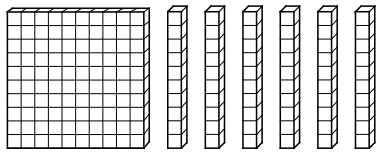

160

b)

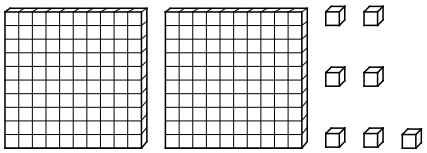

207

c)

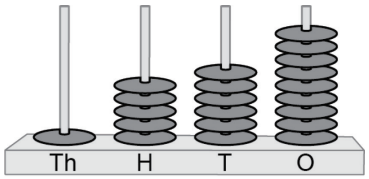

1569

d)

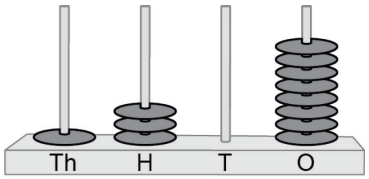

1308

e)

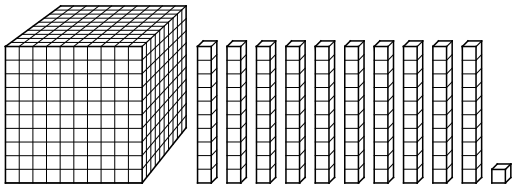

1101

f)

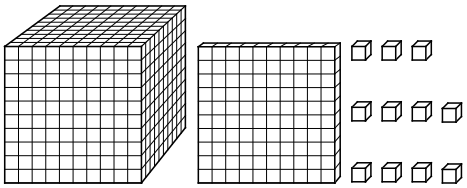

1111

g)

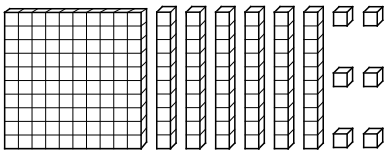

166

h)

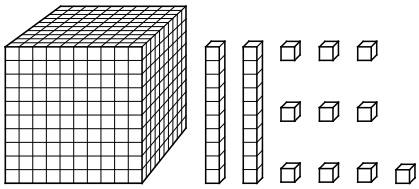

1030

i)

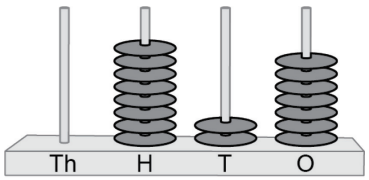

827

j)

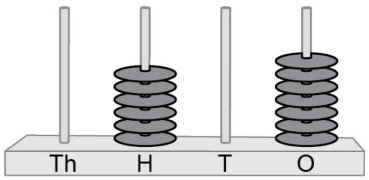

607

© **ERPI** Reproduction and/or adaptation authorized solely for classroom use with the *Numbers*, 2nd Edition, workbooks.